Table Number:_____ Group Name: _____

Group Members:_____ _____ _____

Matching Histograms to Variable Descriptions

Part I: Warm-Up Example

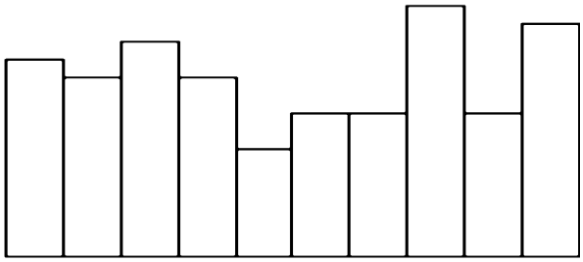

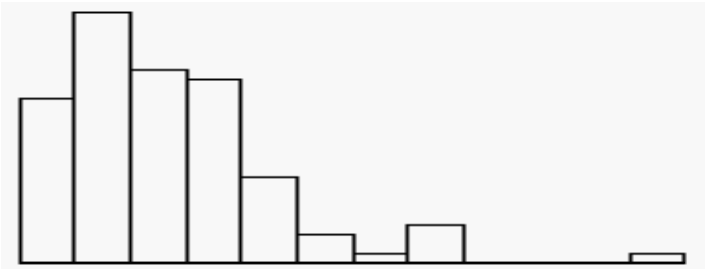

Below are two histograms (the scales have been left off intentionally). One corresponds to the age of people applying for marriage licenses, the other corresponds to the last digit of a sample of social security numbers. Label the horizontal axis of each graph with either AGE or LAST DIGIT, and write an explanation of why you made each choice.

(OVER)

Part II

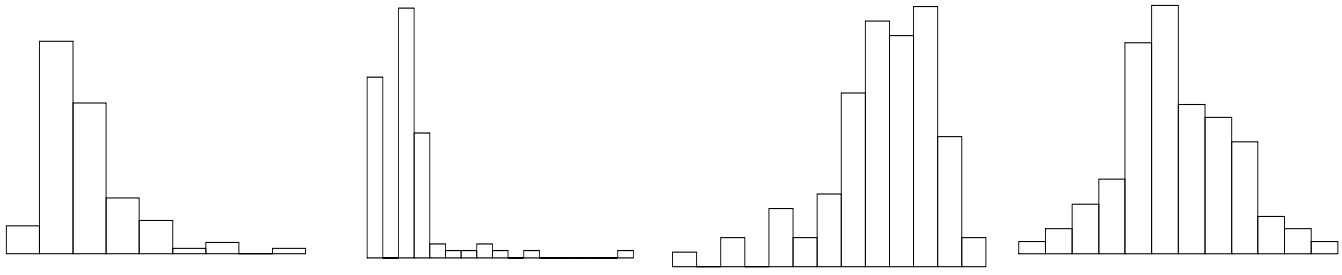

Match each of the following variable descriptions with one of the histograms given below. *Give your reason for each of your matches.* Discuss your answers and justifications with other students in your group.

1. The height of college students in a class. Write the letter under the graph here: _____
   Explain:

2. Number of siblings of college students in a class. Write the letter under the graph here: _____
   Explain:

3. Amount paid for last haircut by college students in a class. Write the letter under the graph here: _____
   Explain:

4. Students' guesses of their professor's age on the first day of class. Write the letter under the graph here: _____
   Explain:

A B C D

References

Rossman, A., Chance, B., & Lock, R. (2001). *Workshop statistics: Discovery with data and Fathom*. Emeryville, CA: Key College Publishing.

Scheaffer, R.L., Watkins, A. Witmer, J., & Gnanadesikan, M., (2004a). *Activity-based statistics: Instructor resources* (2nd edition, Revised by Tim Erickson). Key College Publishing